Title:

Body Geometry

Skill:

Making Polygons with our bodies

Grade Levels:

3 - 6

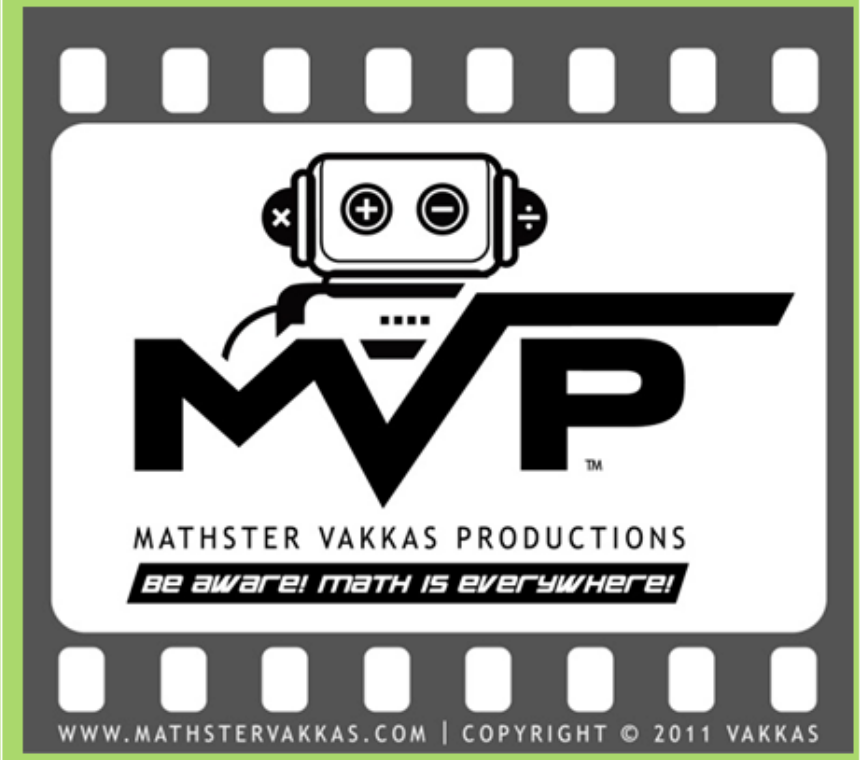

www.mathstervakkas.com

Can you name this 6 sided polygon?

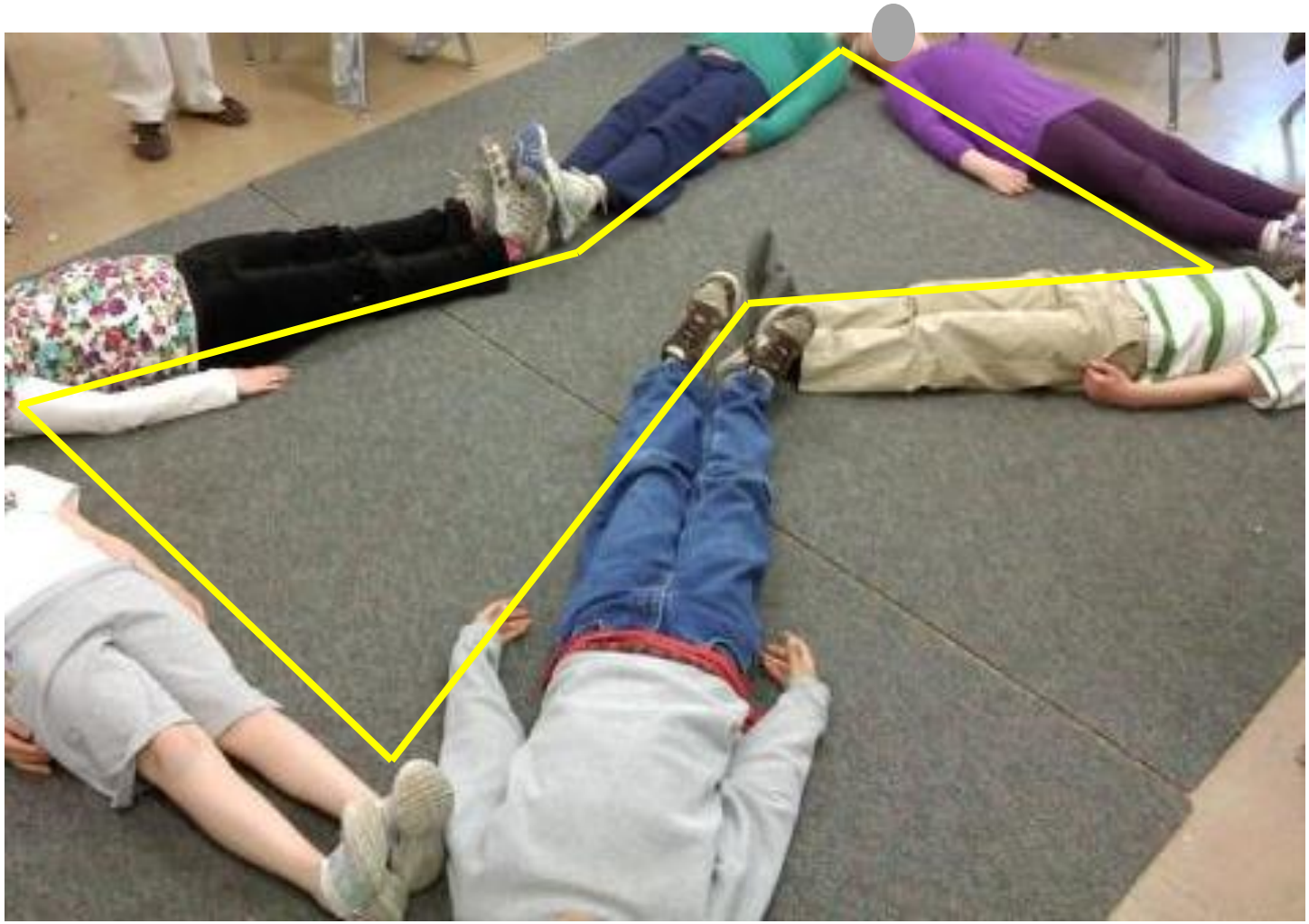

Hexagon

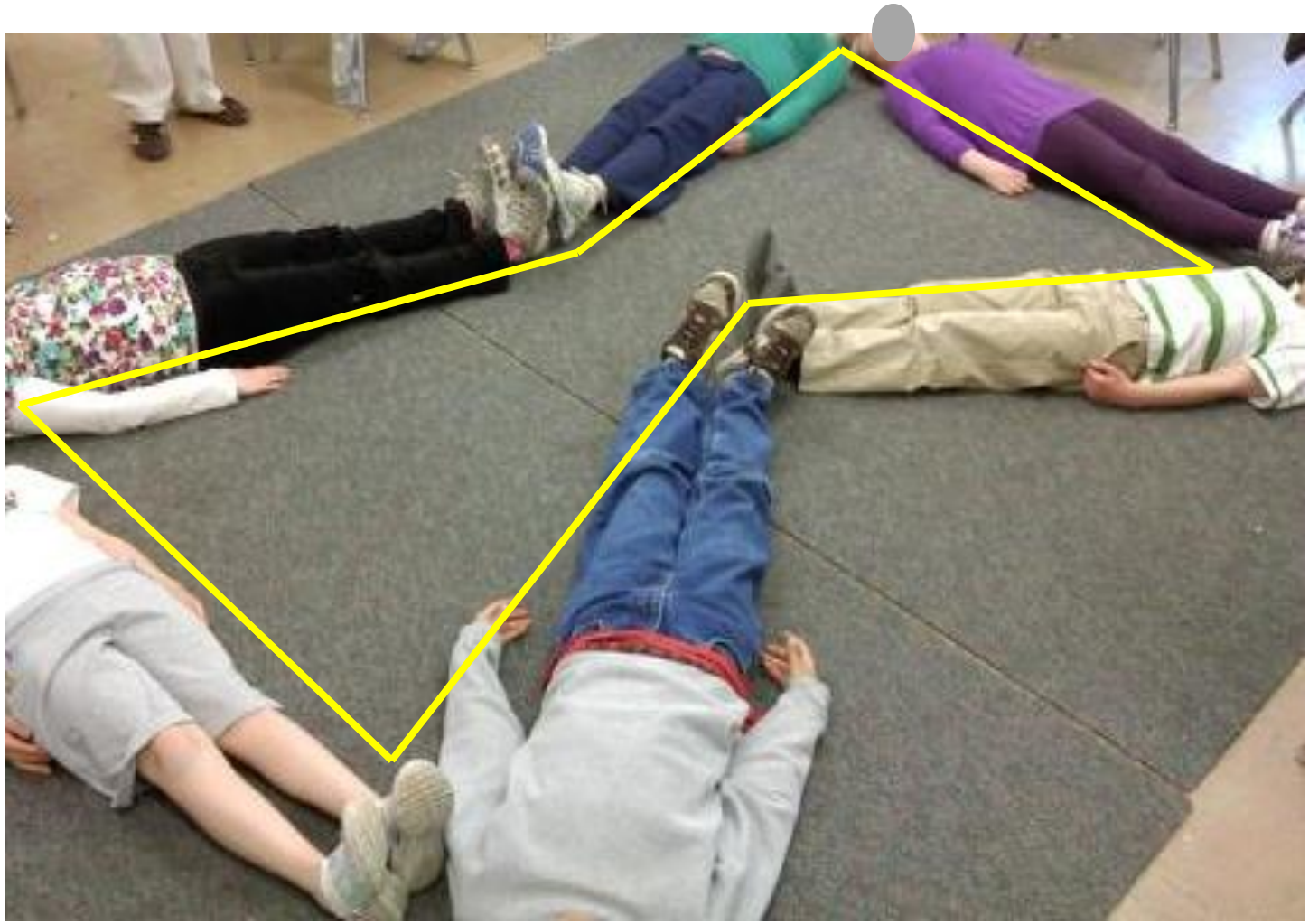

Can you name this 5 sided figure?

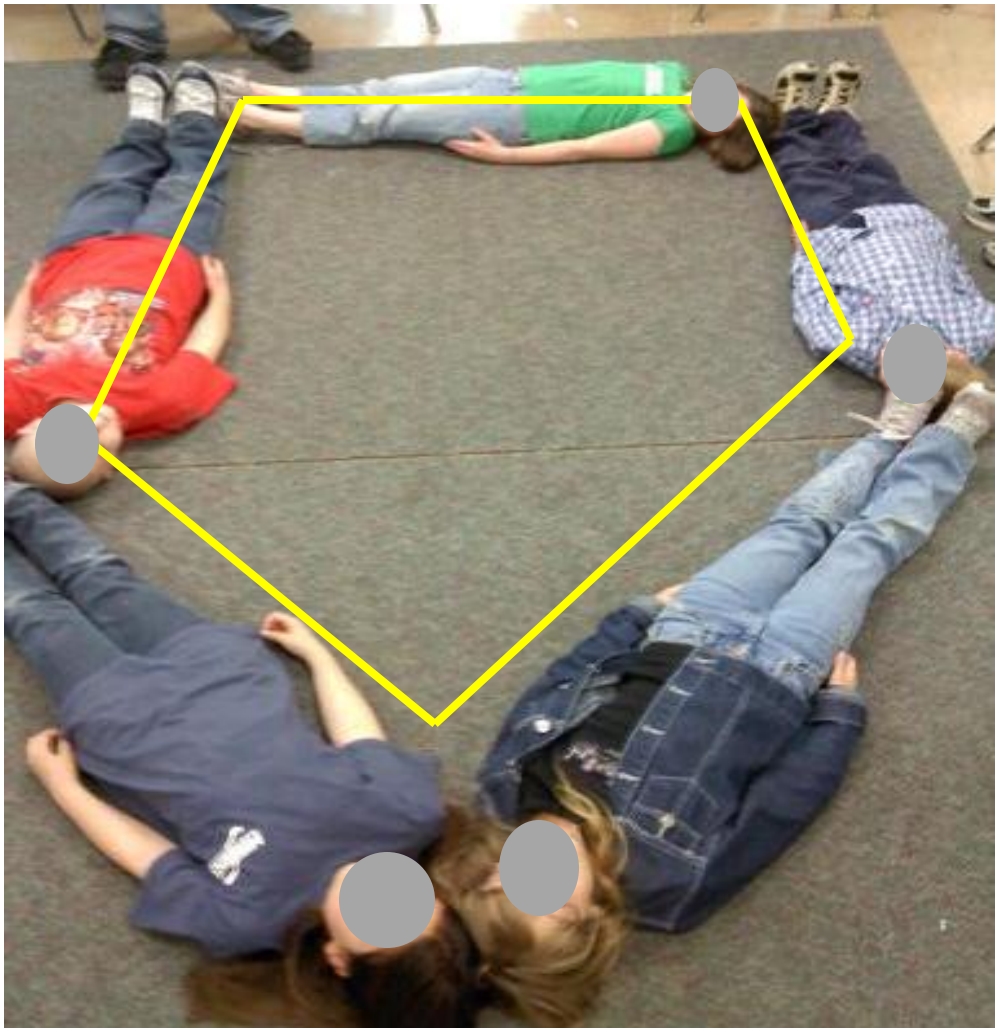

Pentagon

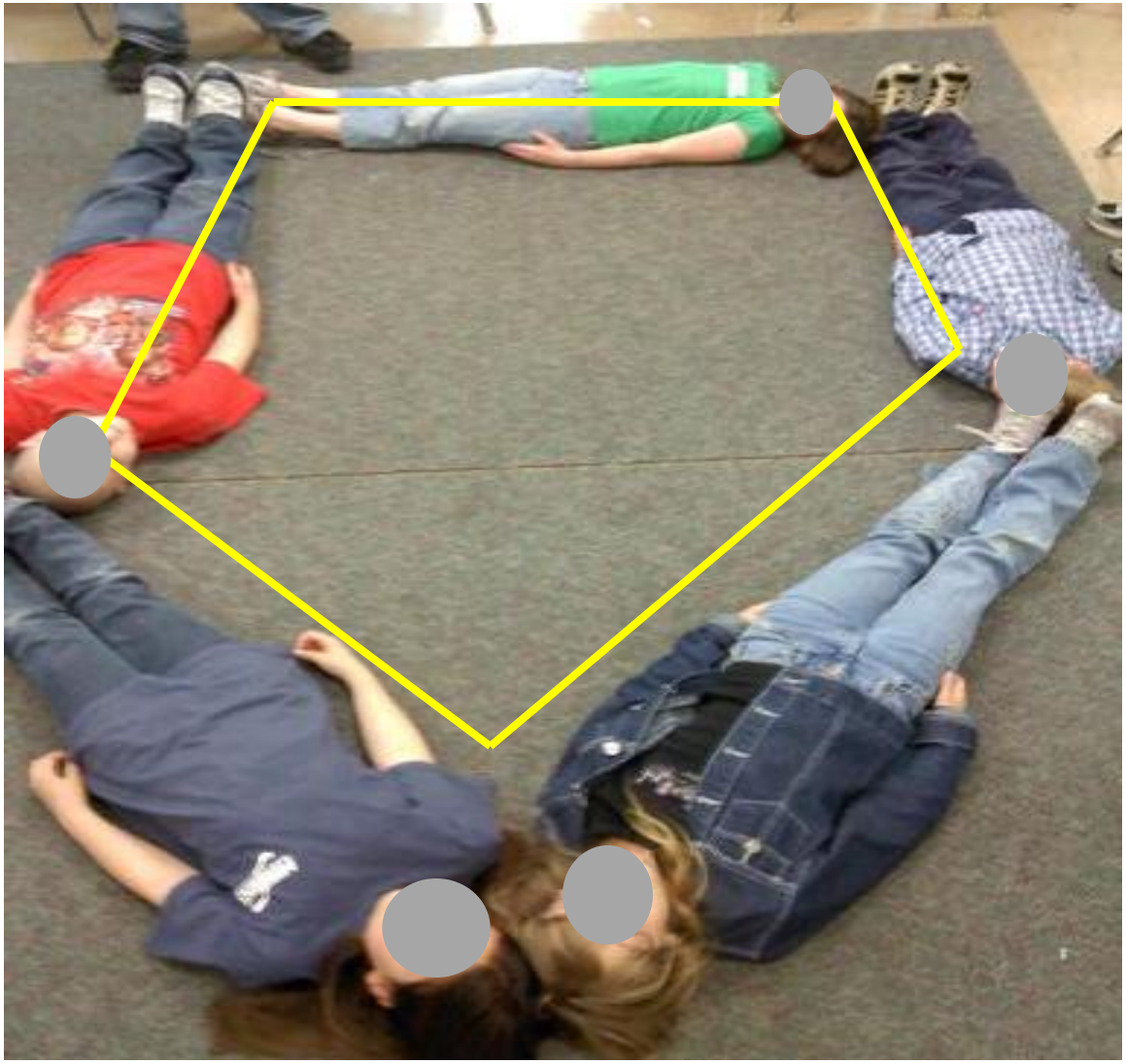

What is this polygon with 2 pair of parallel sides called?

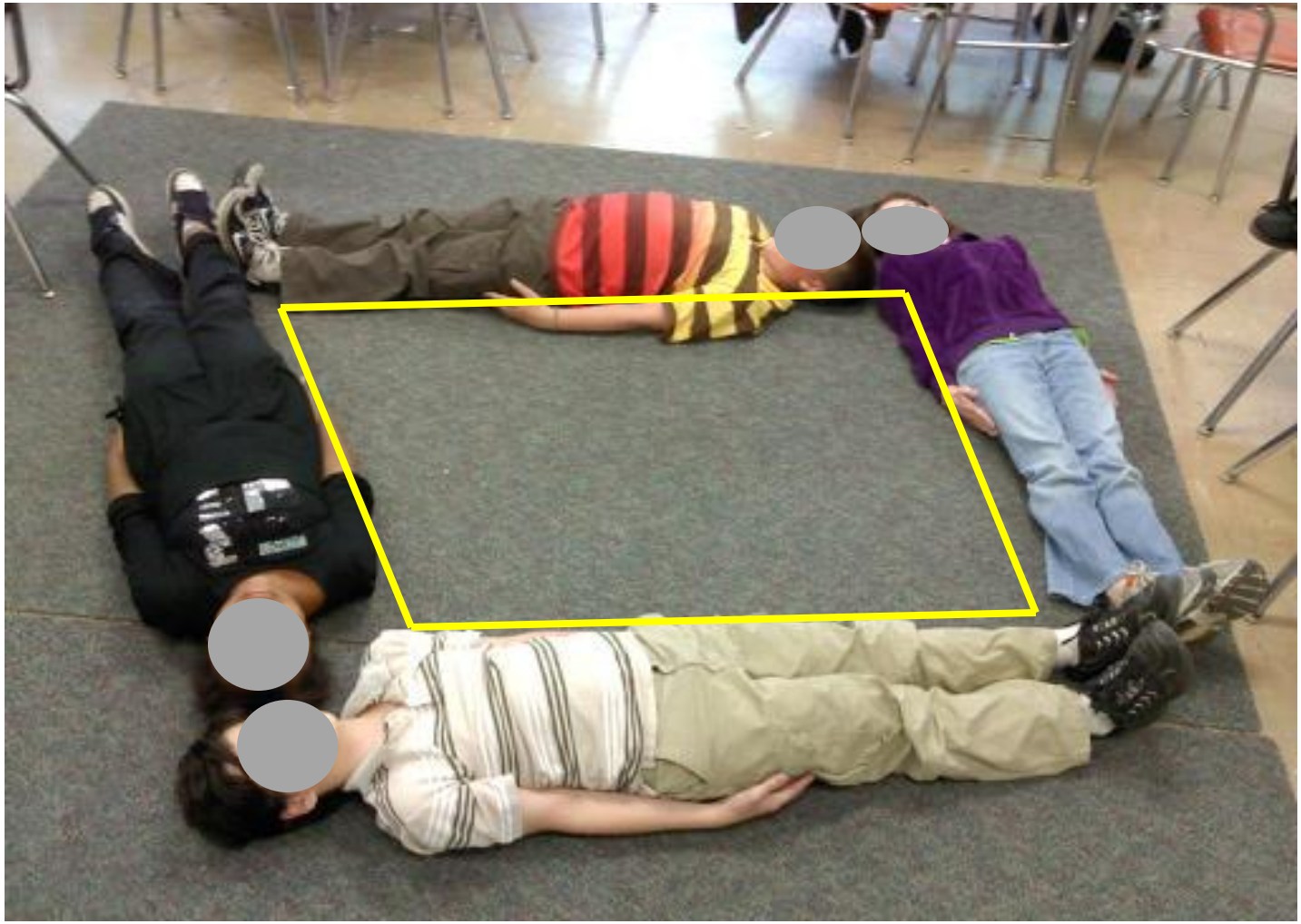

Parallelogram

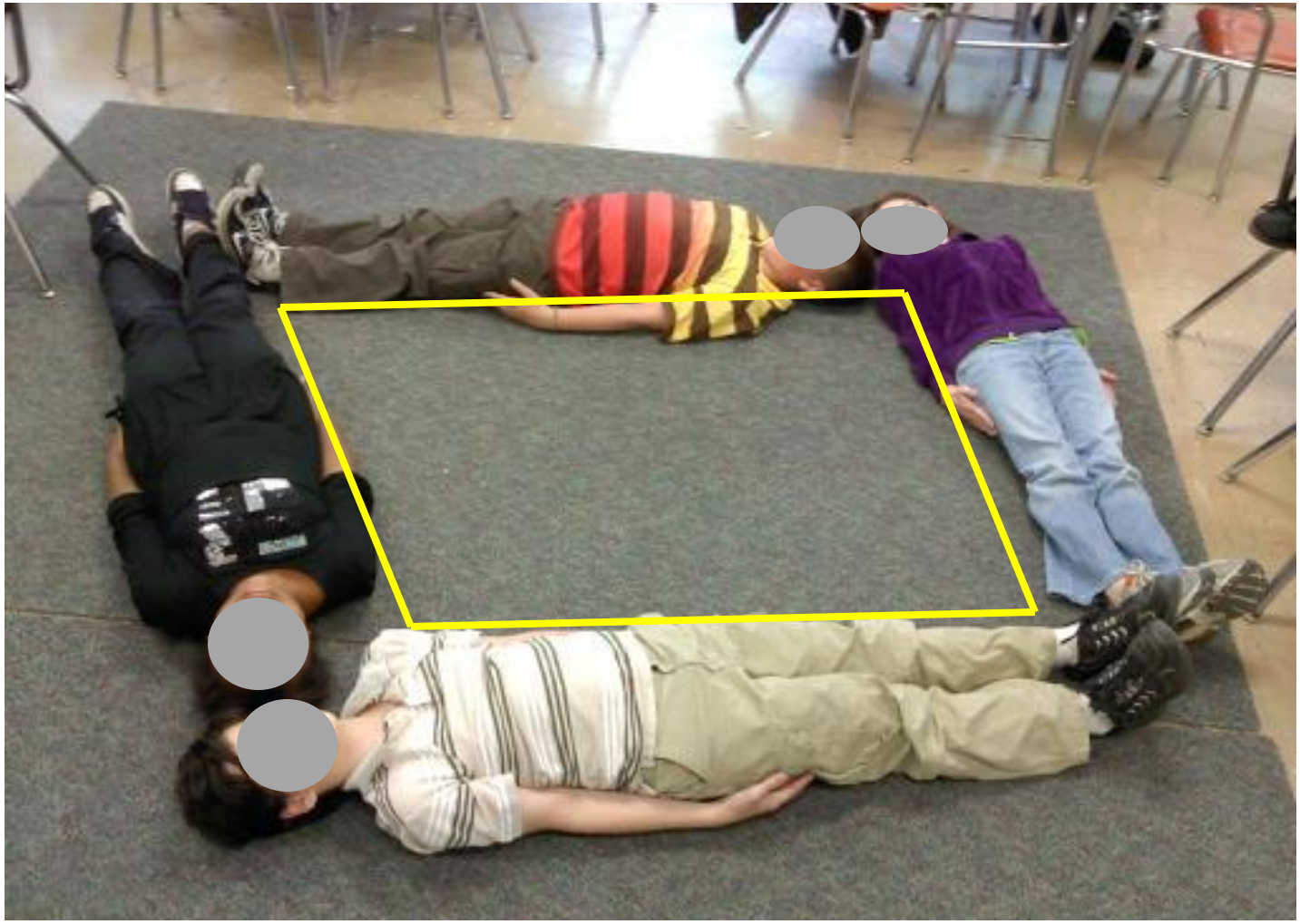

MATHSTER VAKKAS PRODUCTIONS

be aware! math is everywhere!

WWW.MATHSTERVAKKAS.COM | COPYRIGHT © 2011 VAKKAS